1

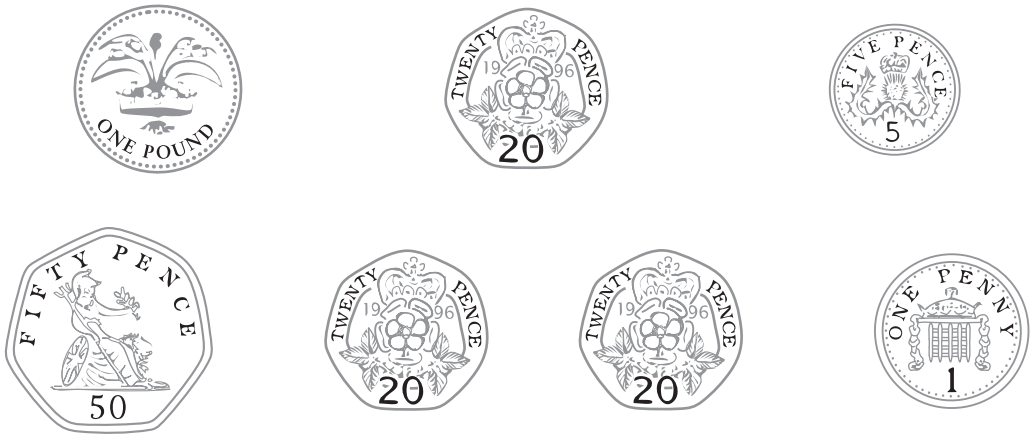

[Extra]

Monica has these coins.

Using only these coins, she gives Marcus **exactly £1.10**?

Which coins does she give to Marcus?

_____

[1 mark]

2

[2001]

£5.40 | £0.65 | 72p | £10 | £2.88

Write these amounts of money in **order of size**, starting with the **smallest** amount.

smallest

[1 mark]

Contains public sector information licensed under the Open Government Licence v3.0
www.nationalarchives.gov.uk/doc/open-government-licence

3

[Extra]

Pat saves 50p coins.

She has saved £7.50

How many 50p coins make £7.50?

[1 mark]

4

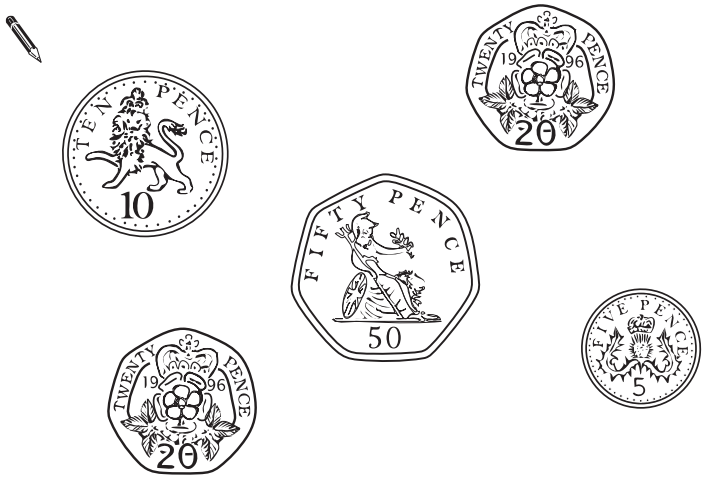

[2009]

Here are five coins.

Stefan takes two coins and Lara takes the other three coins.

Stefan takes **15p more** than Lara.

Tick (✓) the two coins Stefan takes.

[1 mark]

5

[Extra]

Callum saves 20p coins.

He needs £5

So far, he has saved £2.80

How many more 20p coins does he need to make £5?

[1 mark]

6

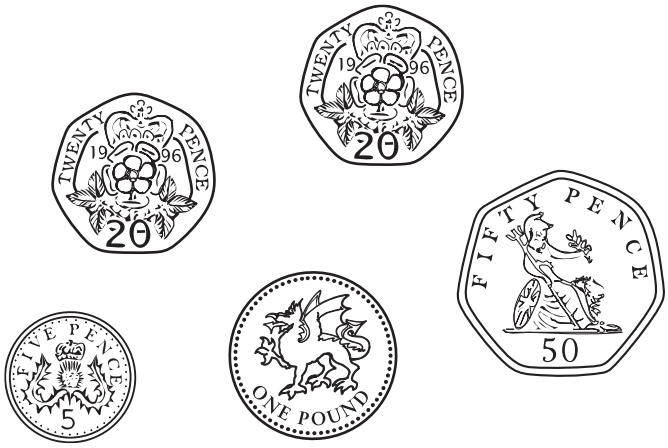

Emily has these coins.

[2008]

How much more money does Emily need to make exactly £5 ?

Nisha has thirty 5p coins and twenty 10p coins.

How much money does she have altogether?

[2 marks]

7 Write these prices in order, starting with the smallest.

[2010]

72p £2.70 £0.27 £7.20 £2.07

smallest

[1 mark]

8

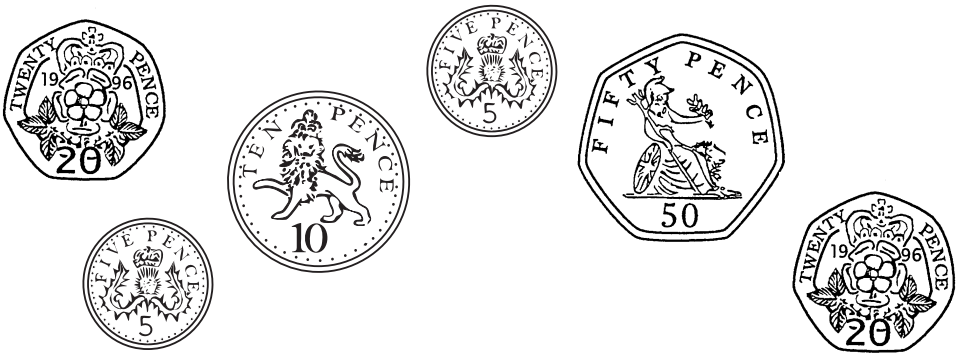

[2012]

Mina and Seb share these coins so that the each have the **same** amount of money.

Mina chooses her coins first.

Seb takes the rest of the coins.

Which coins could Mina choose?

_____

[1 mark]

9

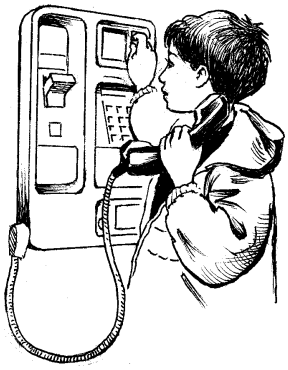

[2001]

Lewis makes a call from a telephone box.

He has **£2** in coins.

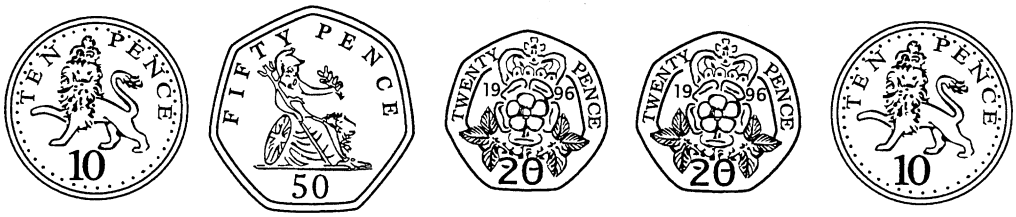

He uses these five coins to make the call.

How much money has he got **left from the £2**?

[1 mark]

10 [2011]

Dev has five coins.

He has £1.60 altogether.

Write what the five coins could be.

[1 mark]

11 [Extra]

Tom's coins

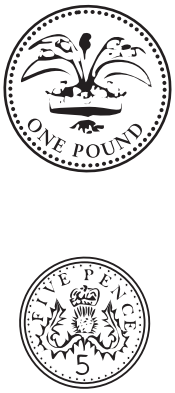

Rifat's coins

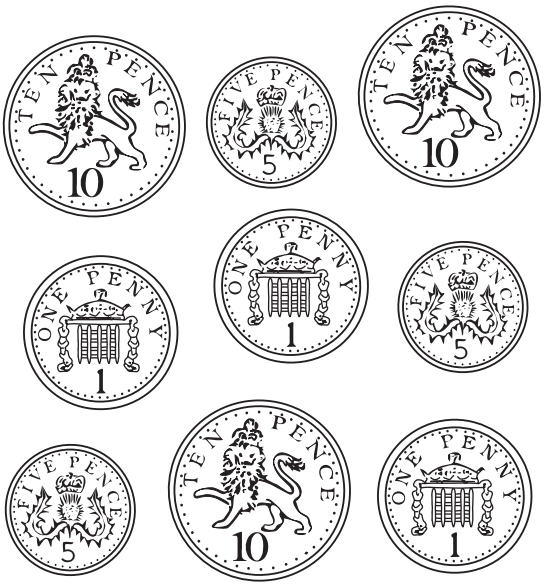

Tom has more money than Rifat.

How much more?

[1 mark]

12 Write these prices in order from smallest to largest.

[2005]

99p £10.50

£0.75 £9 £2.05

smallest largest

[1 mark]

13 Write these prices in order, starting with the **smallest**.

[2012]

£20.50 £25 £2.50 £20.05

£ £ £ £

smallest

[1 mark]

14 Megan has 7 coins that make one pound.

[2014]

The coins are of **only two** different kinds.

What are the 7 coins?

[1 mark]

15

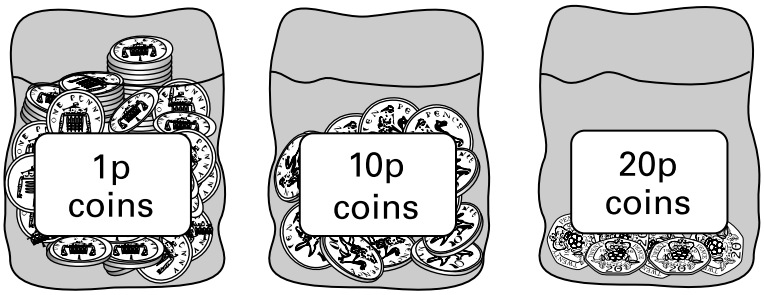

[2003]

Each of these bags contains **£1.60**

Each bag contains only one type of coin.

Complete this table to show how many coins are in each bag.

One has been done for you.

Type of coin	Number of coins
1p	**160**
10p	
20p	

[1 mark]

16 [2007]

Here are some amounts of money.

Circle **all** the amounts that can be made with **three** coins.

71p 72p 73p 74p 75p

[1 mark]

17 [2013]

Here are some sentences about an amount of money.

Mark each sentence with a tick (✓) if it is correct.
Put a cross (✗) if it is not correct.

One has been done for you.

£1.03 can be made with exactly **1** coin.	✗
£1.03 can be made with exactly **2** coins.	
£1.03 can be made with exactly **3** coins.	
£1.03 can be made with exactly **4** coins.	

[2 marks]

18 [2015]

Liam has five coins.

Three of the coins add up to **30p**.

Three of the coins add up to **40p**.

All five coins add up to **£1**

What are the coins that Liam has?

p	p	p	p	p

[1 mark]